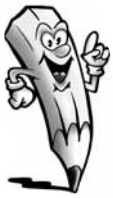

How much would you pay if ... ?

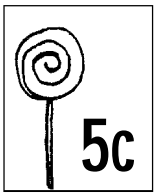

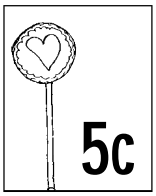

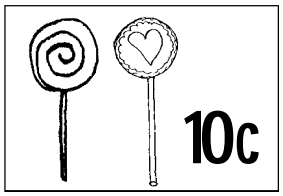

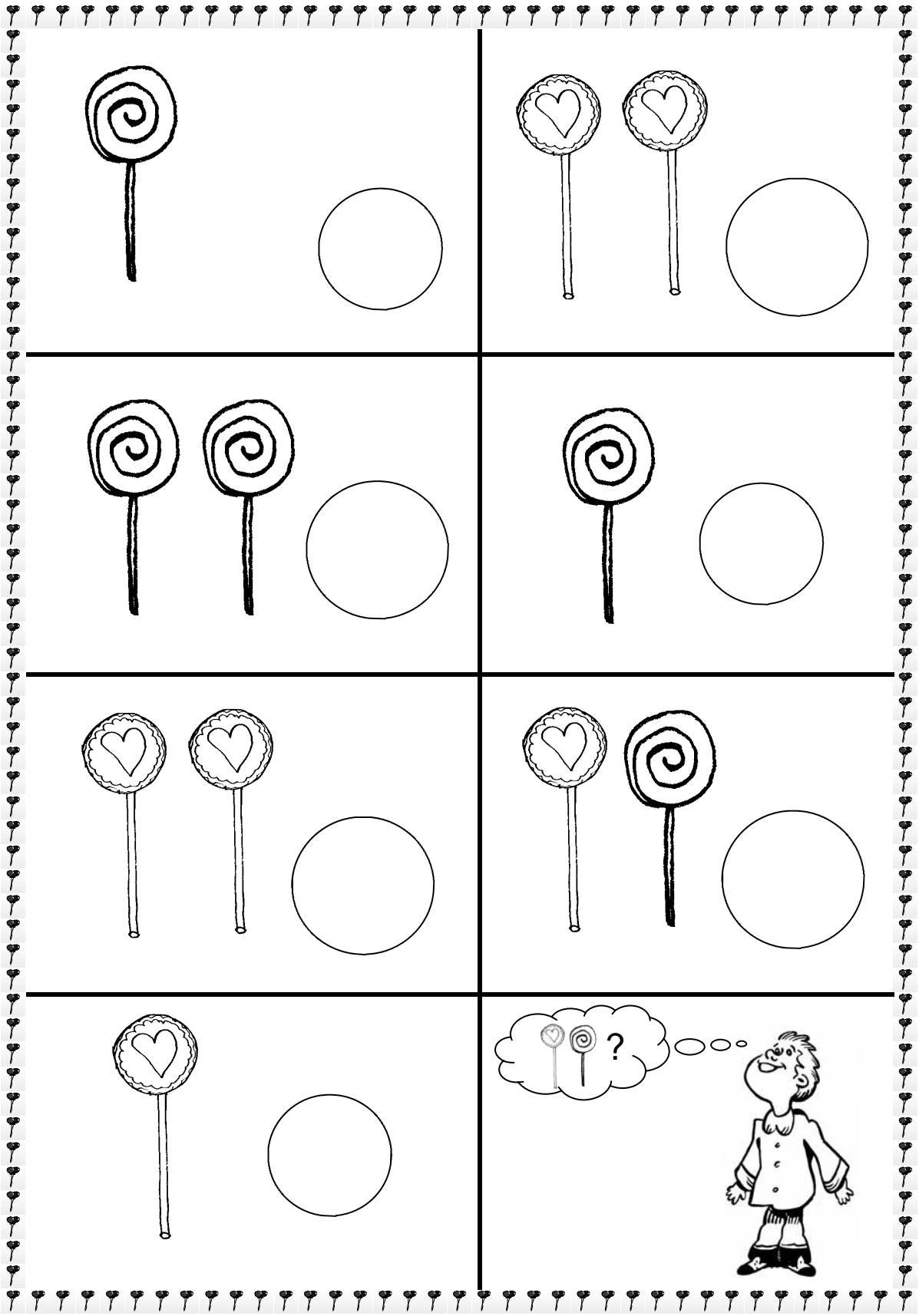

Money in Coins
© Jays' Education

Note: Place a 5c or 10c coin on each circle to pay for the lollipops.

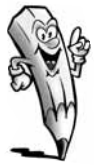

Save all the 50c in the piggybank.

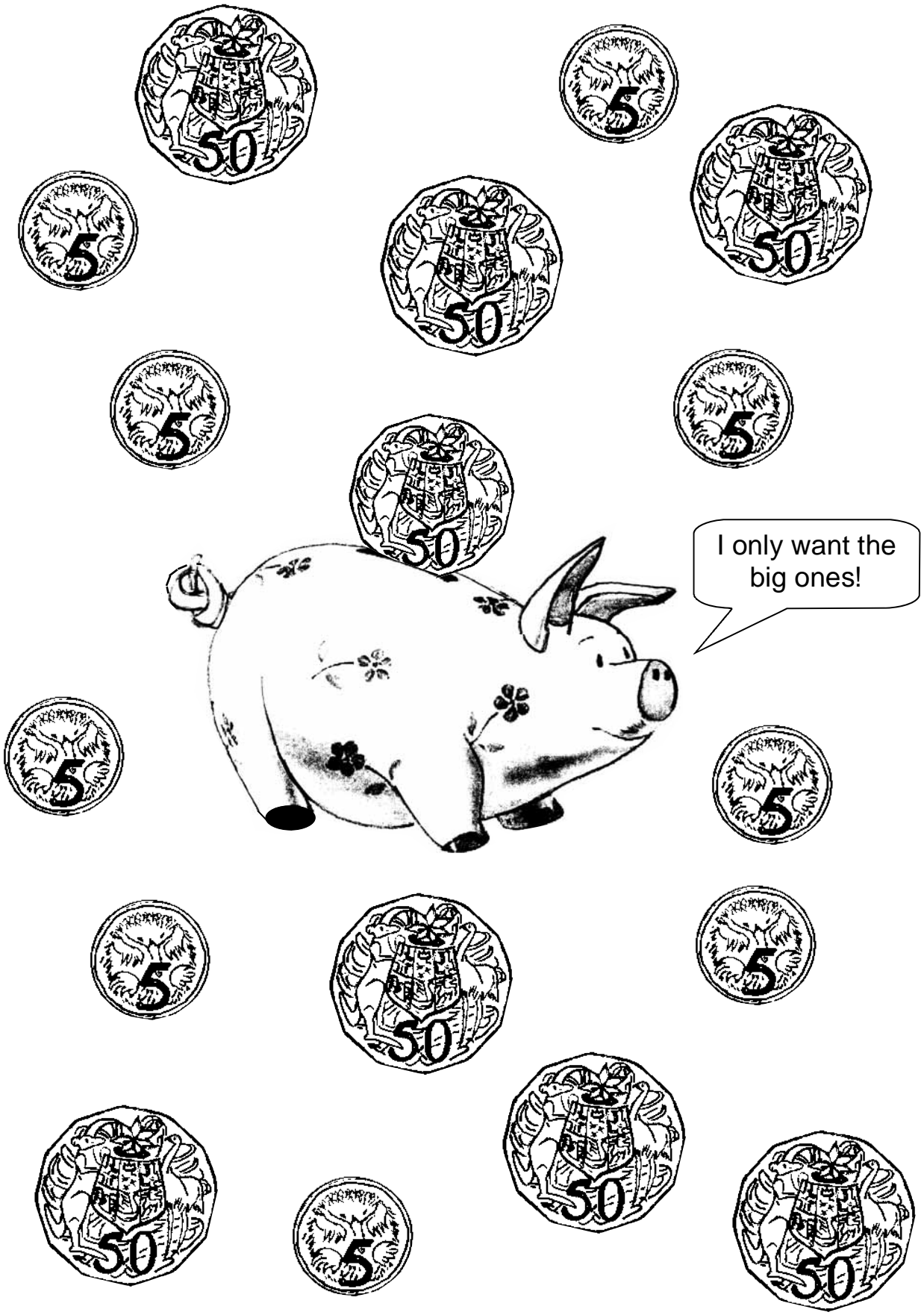

Note: Find and connect the 50c coins with the piggybank.

Money in Coins
© Jays' Education

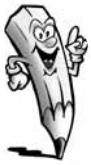

How much do you need?

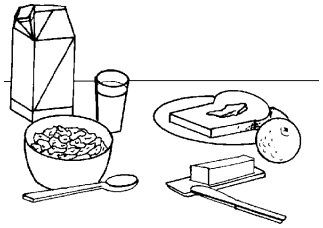

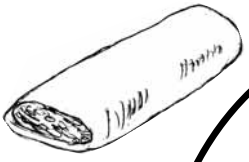

$3

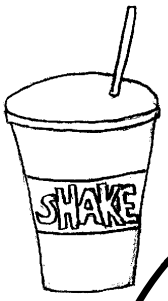

$2

$5

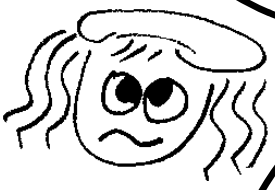

$4

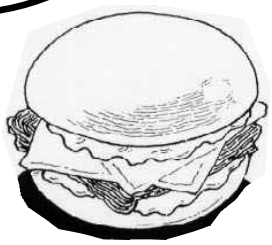

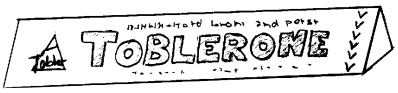

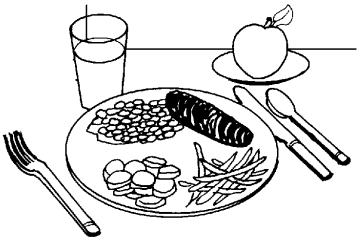

Note: Place the correct amount of coins in each circle.

© Jays' Education

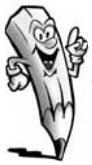

Fruit-shopping list.

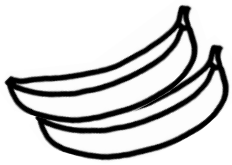	$1.25
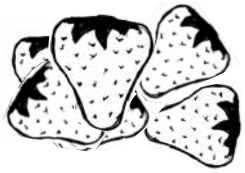	$3.00
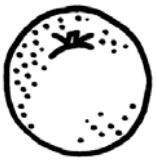	$1.30
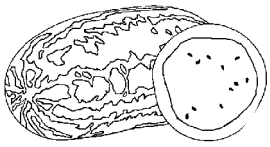	$2.50
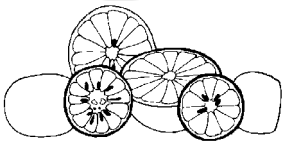	$2.20
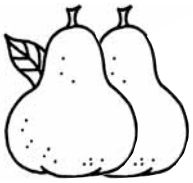	$1.55
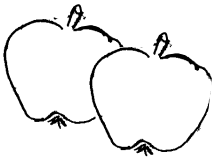	$1.40
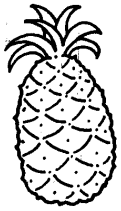	$2.10

Note: Count and get ready the correct coins to pay for the fruit. Place the chosen coins on the circles. Try to choose coins that fill up the circles. Note: Two 50c coins make a $1.

© Jays' Education

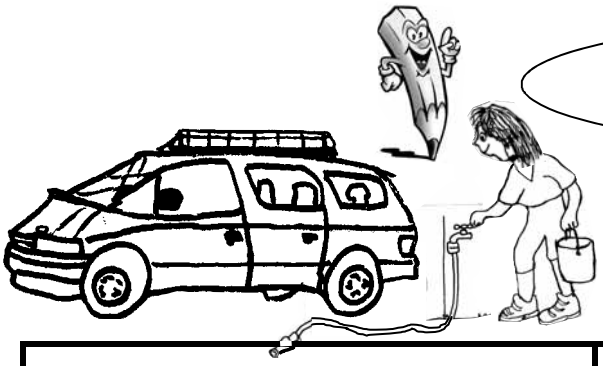

How much did you get?

Total: $

Monday $2	
Tuesday $3	
Wednesday $1	
Thursday $2	
Friday $3	
Saturday $5	
Sunday $3	

Note: Place the correct amount of $1 coins for each day. Count all the money and record the total amount earned this week.

© Jays' Education